Azaan International School

Grade: V ***Worksheet*** **Subject: Social Science**

Name: _____Date: _____ Roll No: ____ Sec:_____

Chapter 3: Structure of the Earth

I. Fill in the blanks:

1. The surface of the earth is made of _____ percentage land and _____ percentage water.

2._____ is the largest country in the world.

3. _____ is the smallest country in the world.

4. As we go deeper inside the Earth, the temperature keeps on _____.

5. _____ occur due to heavy rainfall.

6. _____ in South America is one of the highest active volcanoes in the world.

II.

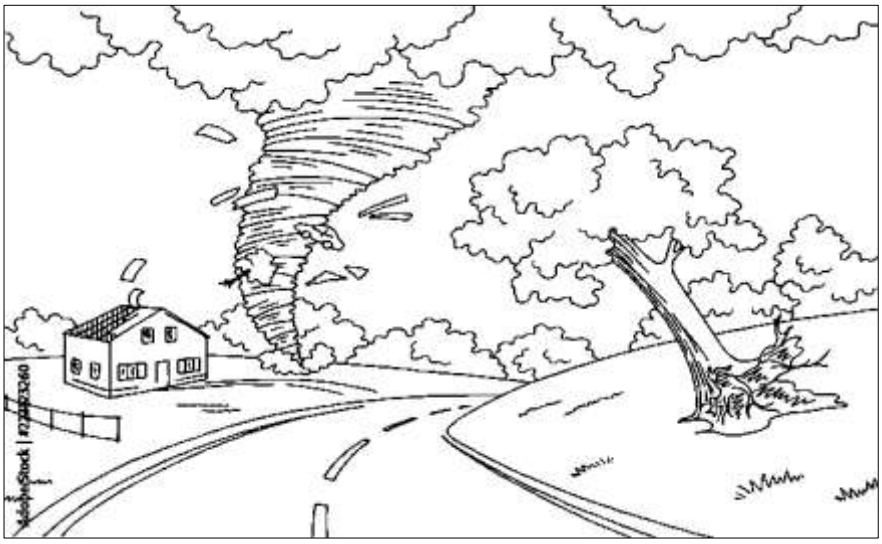

Describe the disaster in 6 to 7 lines using the hints given below:

- Name the type of disaster
- How does it happen?
- What precautions would you take during such disaster?

_____

_____

_____

_____

_____

_____

_____

III.

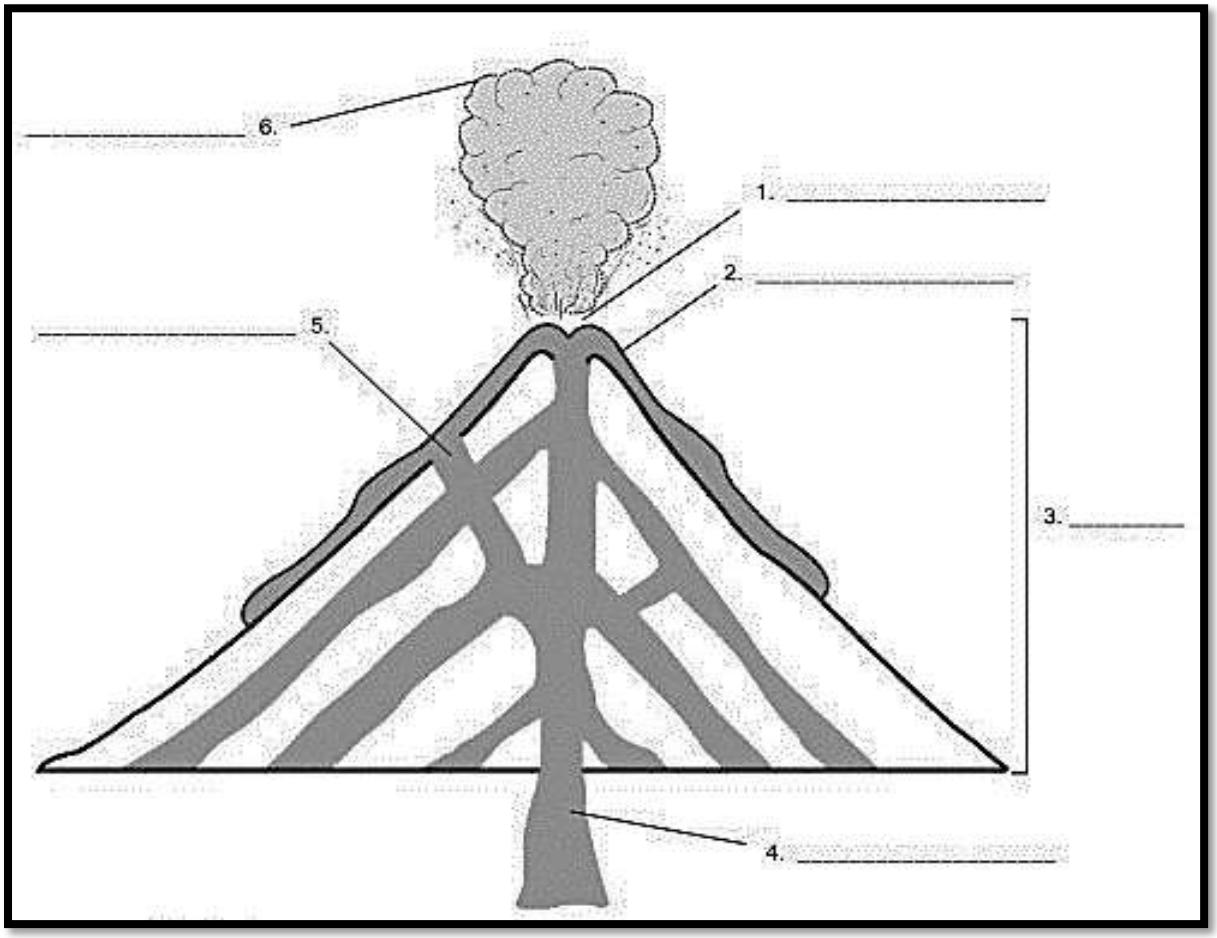

Label the parts of volcano with the help of the help box given below:

Magma	lava	vent	Crater	cone	dust, ash and rock

IV. State True or False:

1. The place where earthquake begins, below the Earth's surface is called Epicenter.

   ( )

2. Semiology is the study of earthquakes. ( )

3. The point on the Earth's surface just above the focus is called Epicenter. ( )

4. In India Himalayan Region are more prone to earthquake. ( )

5. We should not use lift during or immediately after an earthquake. ( )

V.

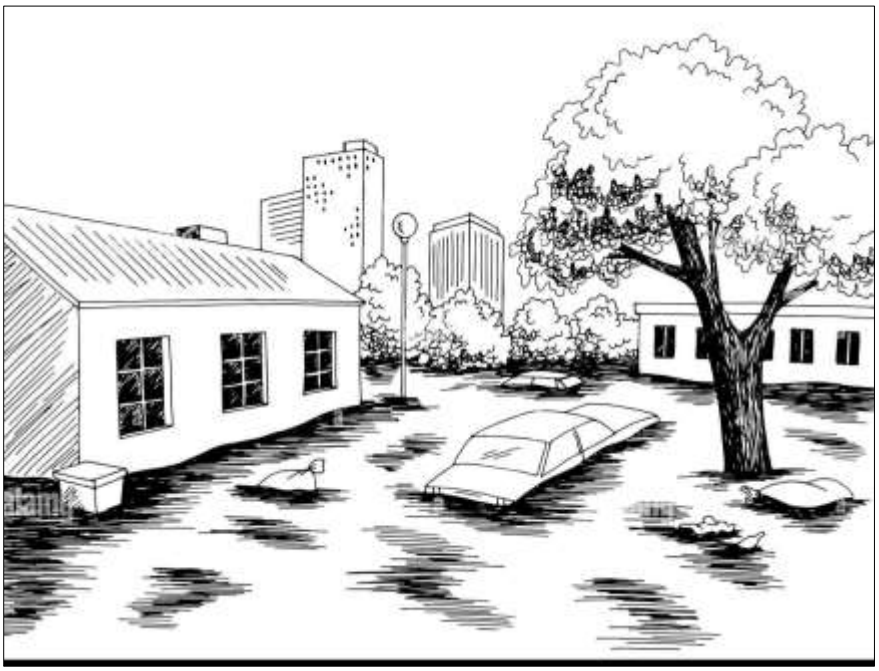

Look at the picture and answer the following questions:

1. Which natural disaster is shown in the picture?

_____

2. How does it occur?

_____

3. How does it affect the lives of the people?

_____

4. How would you help the people affected by such disaster?

_____

5. What precaution you would take?

_____

6. Which parts of India are more prone to this disaster?

_____

* * * * *